Indian Institute of Technology Kanpur

TA101 : Engineering Graphics

January-May 2008

Homework No. 7

Isometric Projections I

Question 1

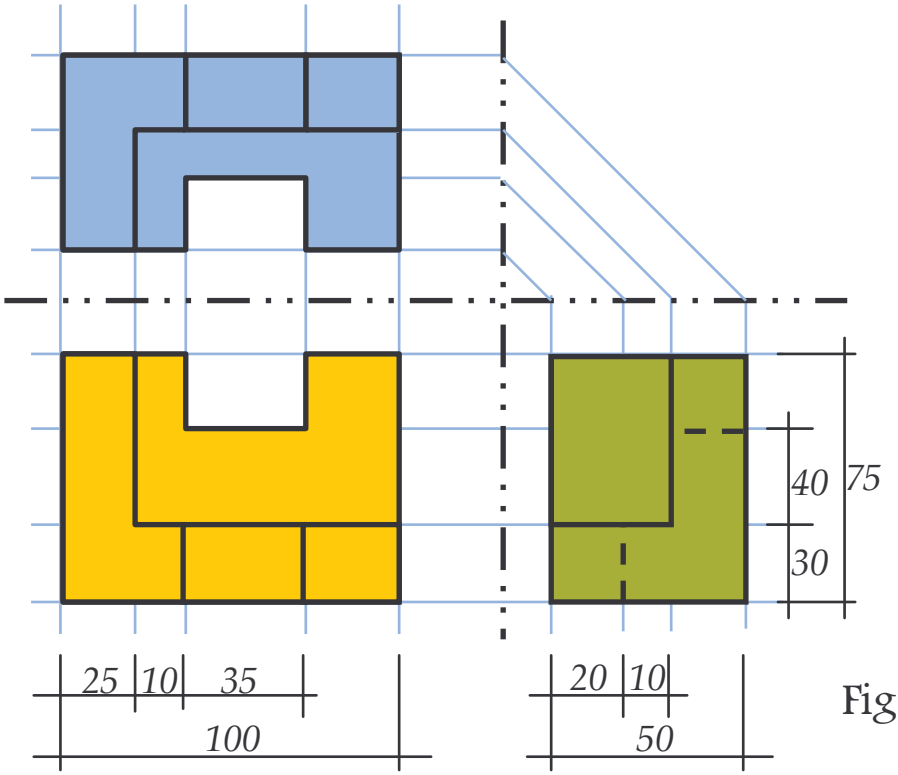

Figure 1

Draw the isometric *projection* of the object shown in Figure 1 based on the three given orthographic views in THIRD ANGLE PROJECTION. All dimensions are in mm.

Question 2

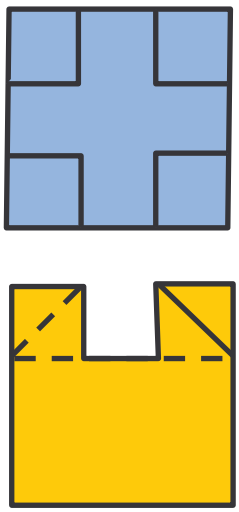

Figure 2

Make isometric *drawings* of the objects shown in Figures 2-4 based on the top and front orthographic views. There could be multiple answers!! Use proportional dimensions.

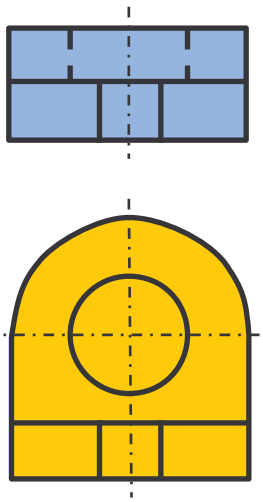

Figure 3

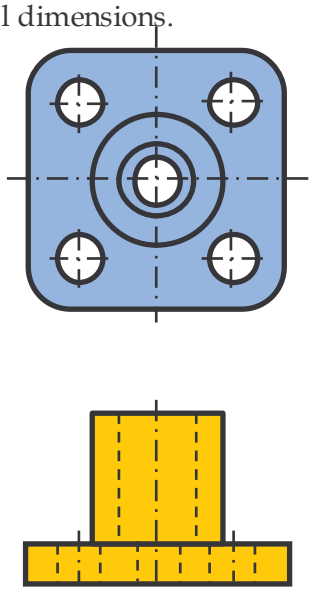

Figure 4